



Name: _____
Date: _____

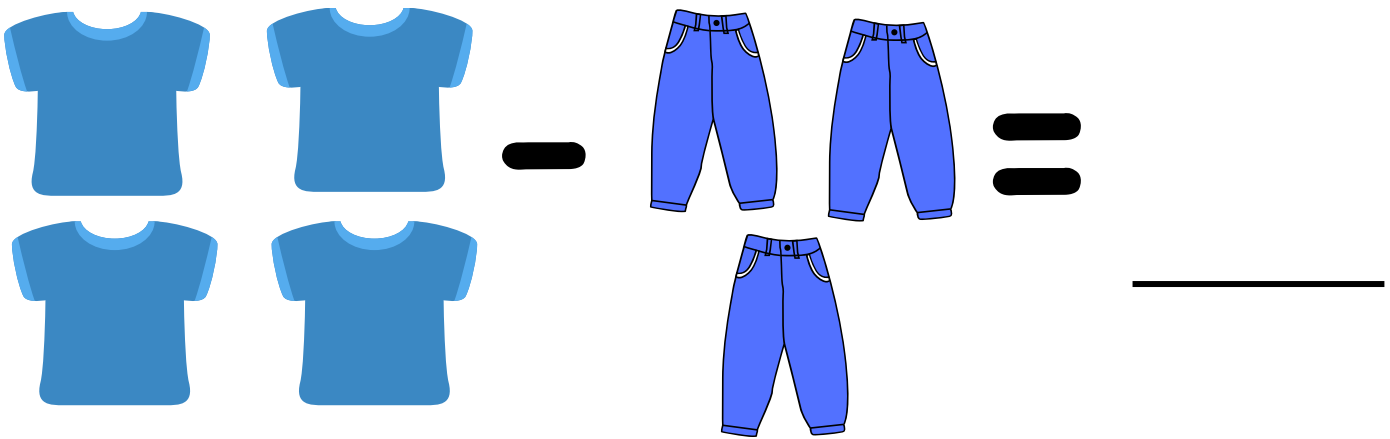
KINDERGARDEN SUBTRACTION



A yellow fish with orange stripes is on the left. A minus sign is in the middle. A blue dolphin is on the right. An equals sign is to the right of the dolphin. A horizontal line is below the equals sign.



Six red umbrellas are arranged in two rows of three on the left. A minus sign is in the middle. Two blue sneakers with yellow accents are on the right. An equals sign is to the right of the sneakers. A horizontal line is below the equals sign.




Four blue t-shirts are arranged in two rows of two on the left. A minus sign is in the middle. Three blue pairs of pants are on the right. An equals sign is to the right of the pants. A horizontal line is below the equals sign.

Name: _____
Date: _____

KINDERGARDEN SUBTRACTION

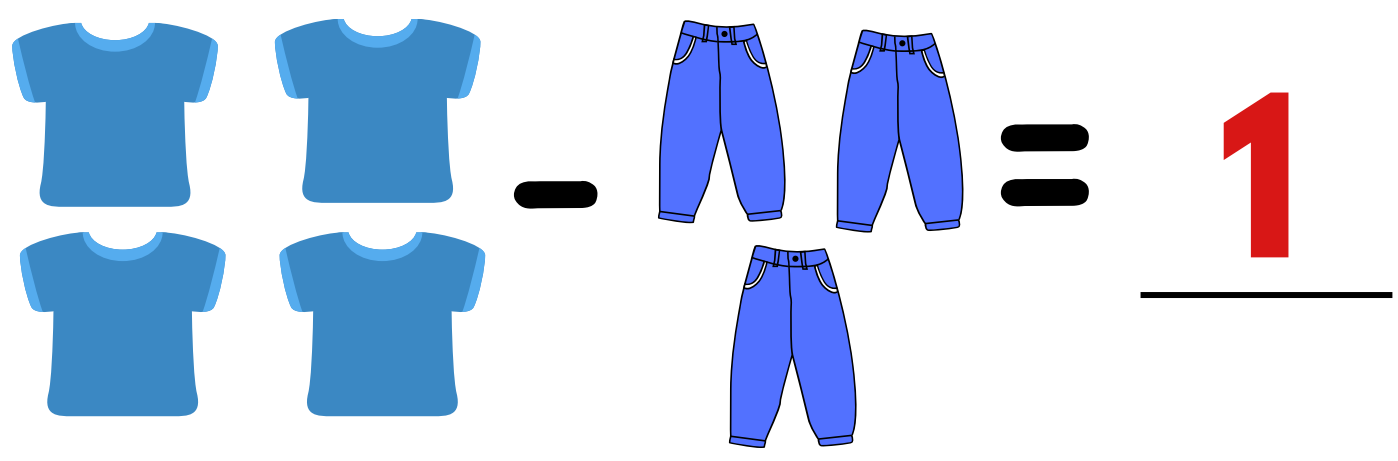
Answer Key



A yellow fish with orange stripes is shown on the left. A minus sign is in the center. To the right is a blue and white dolphin. Further right is an equals sign, followed by a large red number 0 with a horizontal line underneath it.



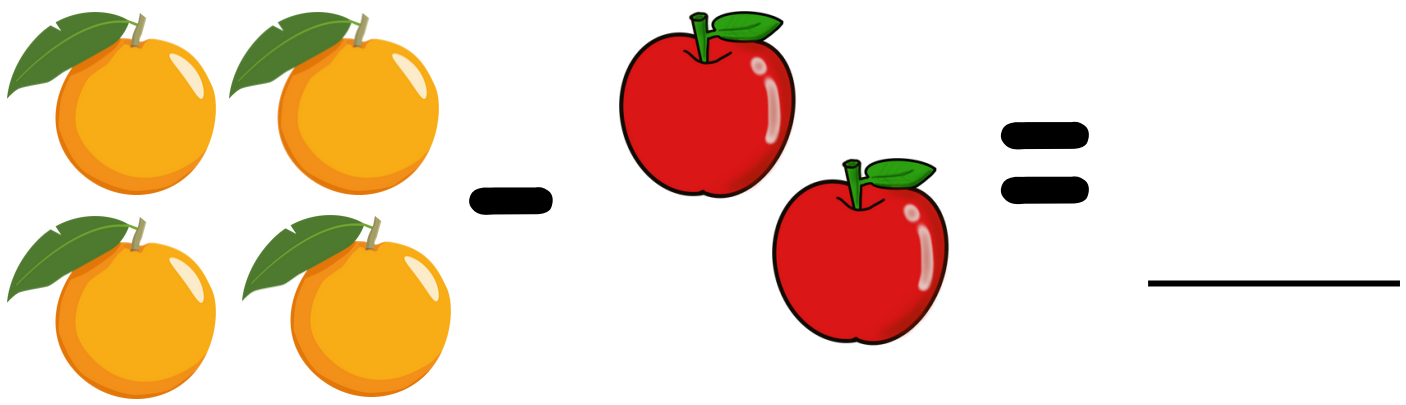
Four red umbrellas are arranged on the left. A minus sign is in the center. To the right are two blue and yellow sneakers. Further right is an equals sign, followed by a large red number 4 with a horizontal line underneath it.




Four blue t-shirts are arranged in two rows of two on the left. A minus sign is in the center. To the right are three blue pairs of pants (two on top, one on the bottom). Further right is an equals sign, followed by a large red number 1 with a horizontal line underneath it.

Name: _____
Date: _____


KINDERGARDEN SUBTRACTION



4 oranges minus 2 apples equals _____



3 pears minus 1 mango equals _____

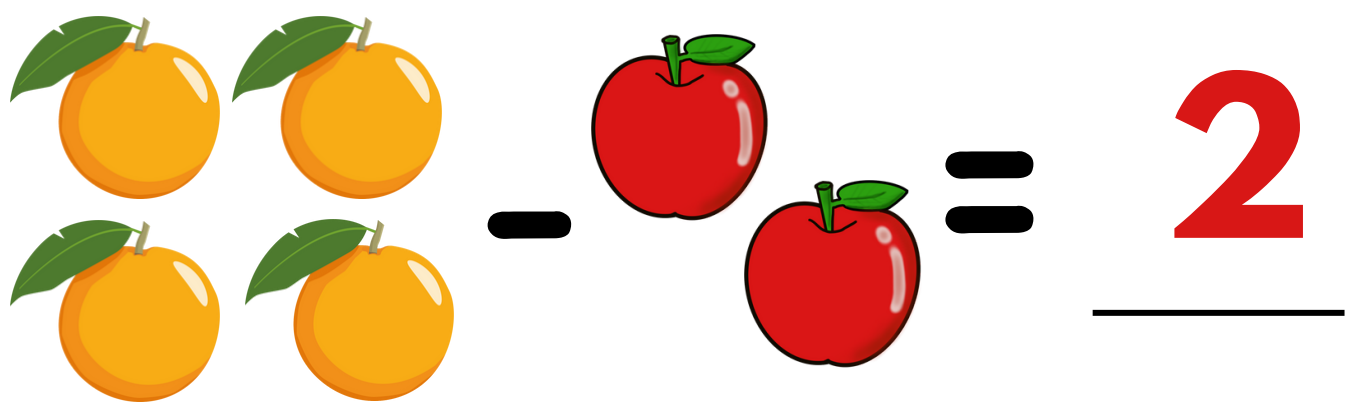


2 cherries minus 1 strawberry equals _____


Name: _____
Date: _____

KINDERGARDEN SUBTRACTION


ANSWER KEY



4 oranges minus 2 apples equals 2




3 pears minus 1 mango equals 2



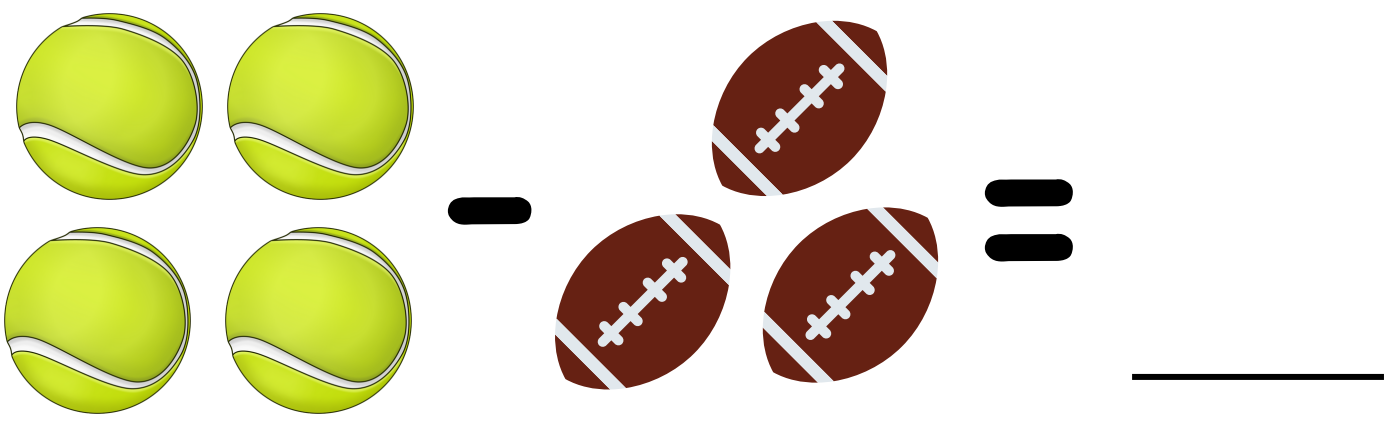
2 cherries minus 1 strawberry equals 1

Name: _____
Date: _____


KINDERGARDEN SUBTRACTION



5 beach balls - 1 soccer ball = _____



4 tennis balls - 3 footballs = _____




2 basketballs - 2 baseballs = _____

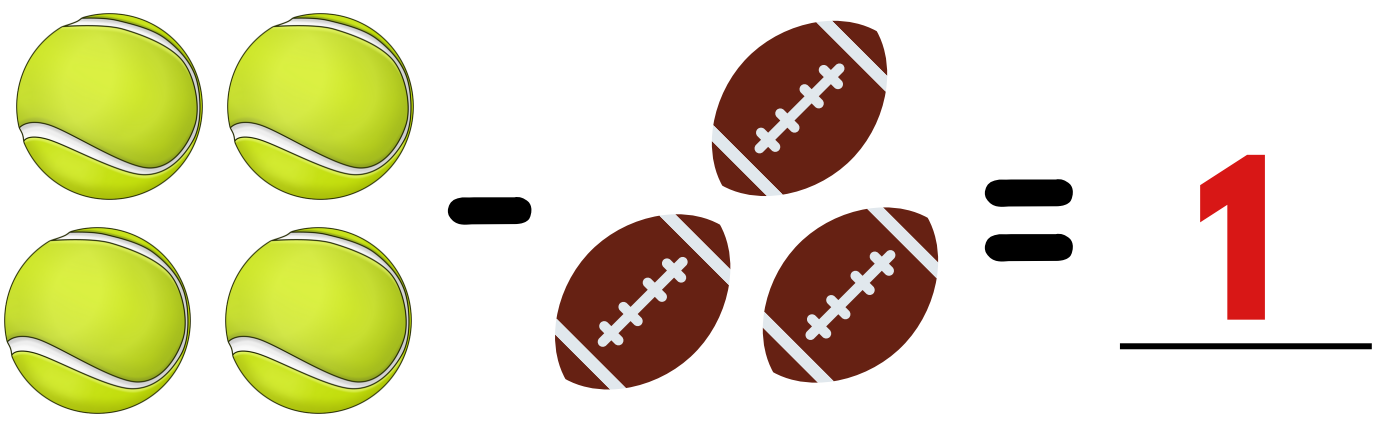
Name: _____
Date: _____

KINDERGARDEN SUBTRACTION


ANSWER KEY



5 beach balls - 1 soccer ball = 4



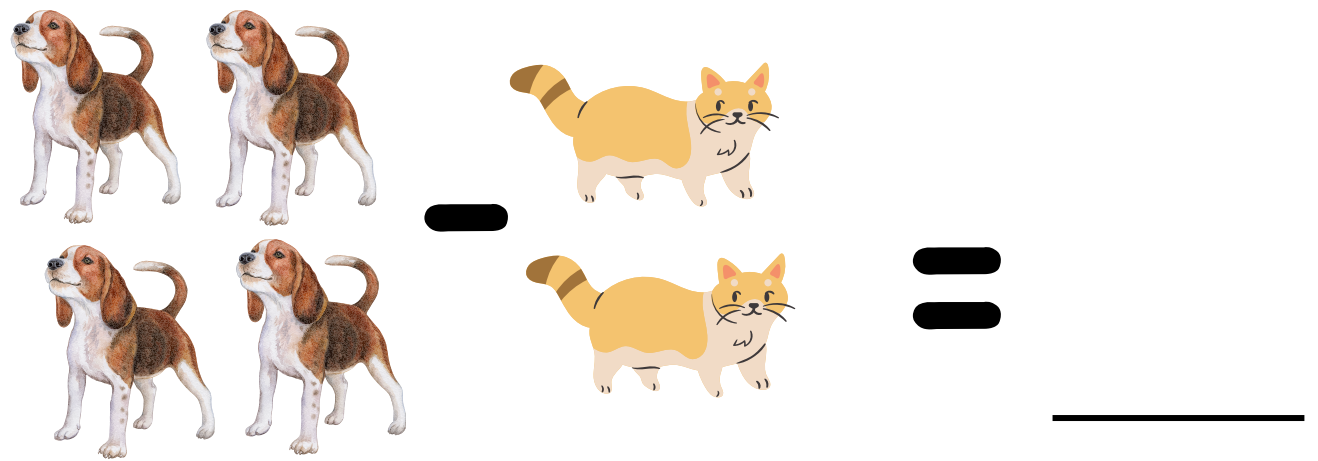


4 tennis balls - 3 footballs = 1



2 basketballs - 2 baseballs = 0

Name: _____
Date: _____


KINDERGARDEN SUBTRACTION




Name: _____
Date: _____

KINDERGARDEN SUBTRACTION

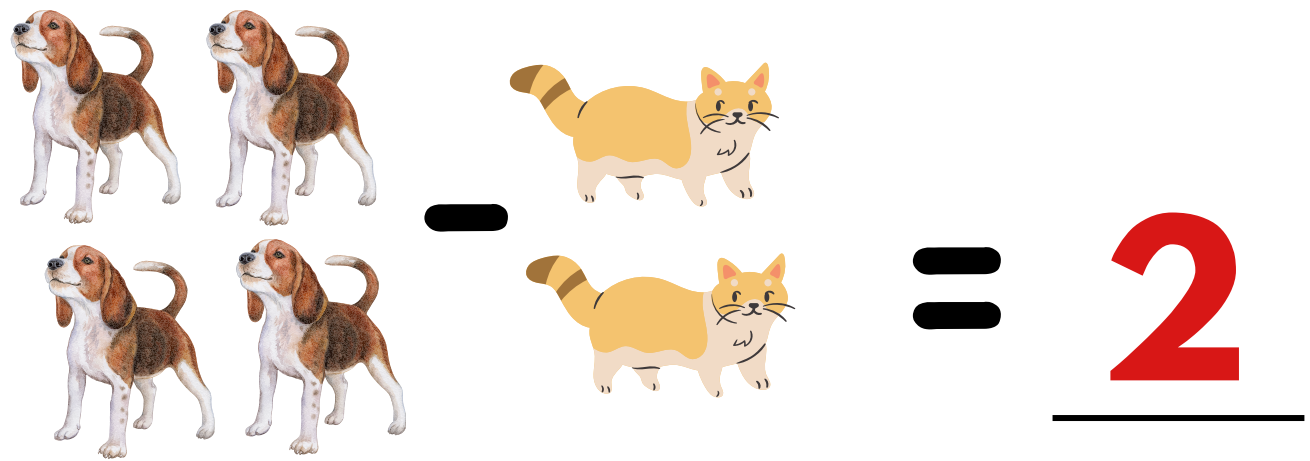
ANSWER KEY



3 lions - 2 tigers = 1



4 foxes - 1 elephant = 3



4 beagles - 2 cats = 2